Telling time - 5 minute intervals

Grade 3 Time Worksheet

Write the time below each clock.

1.

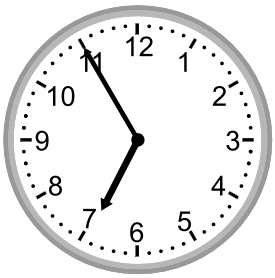

2.

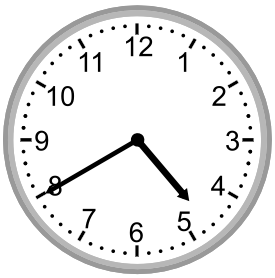

3.

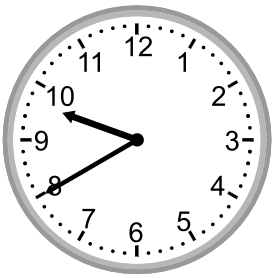

4.

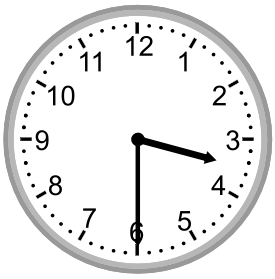

5.

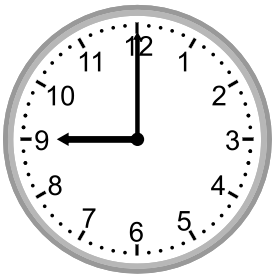

6.

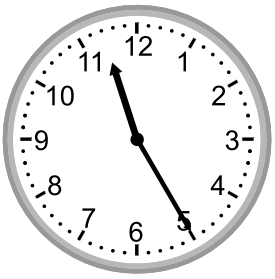

7.

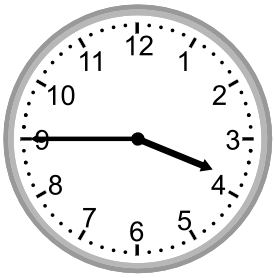

8.

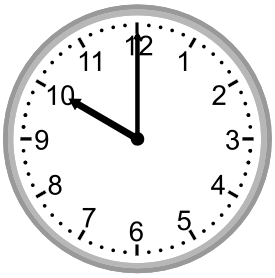

9.

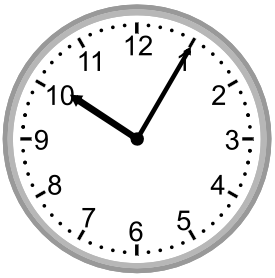

© www.k5learning.com

Telling time - 5 minute intervals

Grade 3 Time Worksheet

Write the time below each clock.

1.
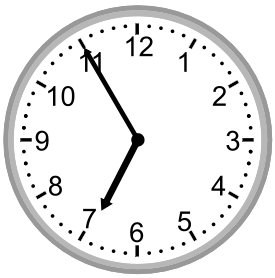
6:55

2.
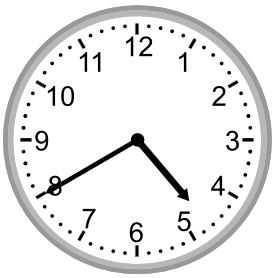
4:40

3.
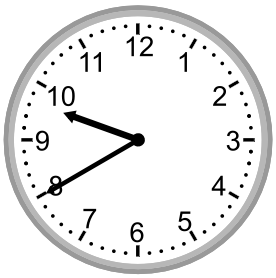
9:40

4.
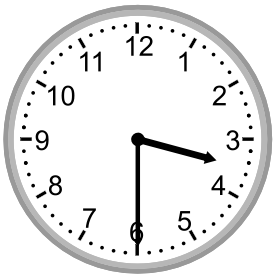
3:30

5.
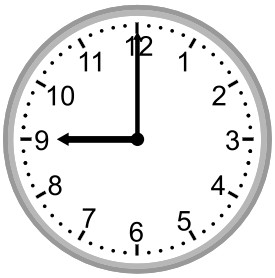
9:00

6.
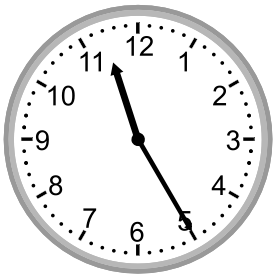
11:25

7.
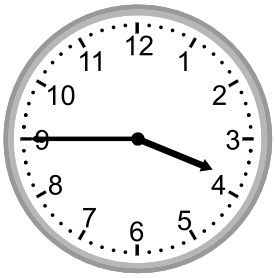
3:45

8.
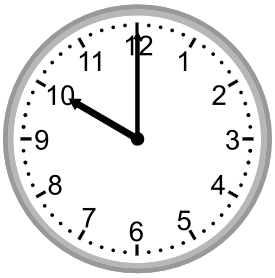
10:00

9.
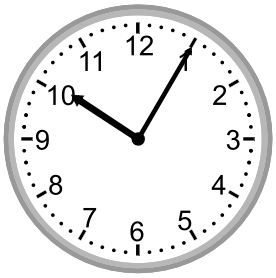
10:05

© www.k5learning.com