Parallel and perpendicular lines

Grade 3 Geometry Worksheet

What are these lines? Fill in the blanks with “parallel”, “perpendicular” or “intersecting”.

_____	_____	_____
_____	_____	_____
_____	_____	_____
_____	_____	_____

© www.k5learning.com

Answers

parallel	intersecting	parallel
intersecting	perpendicular	parallel
intersecting	parallel	perpendicular
perpendicular	intersecting	perpendicular

© www.k5learning.com