Parallel, perpendicular & intersecting lines

Grade 3 Geometry Worksheet

Parallel lines do not intersect or touch each other at any point.
Perpendicular lines form right angles (90°) when they intersect.
Intersecting lines cross at one point.

Write "**parallel**", "**perpendicular**" or "**intersecting**" below each pair of lines.

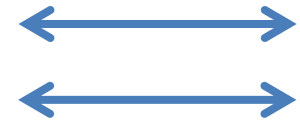

_____

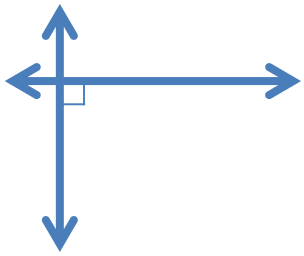

_____

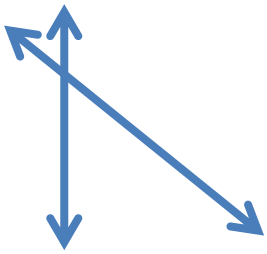

_____

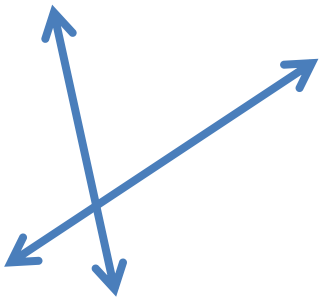

_____

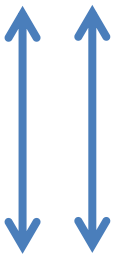

_____

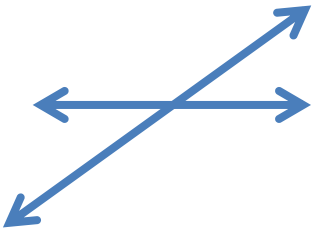

_____

Draw the following:

Parallel lines	Perpendicular lines	Intersecting lines

© www.k5learning.com

Answers

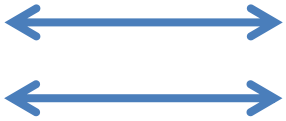 parallel	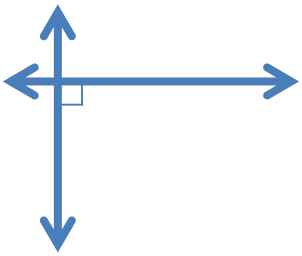 perpendicular	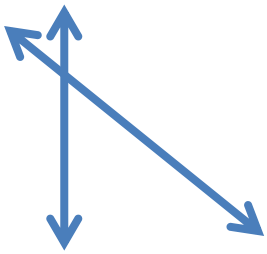 intersecting
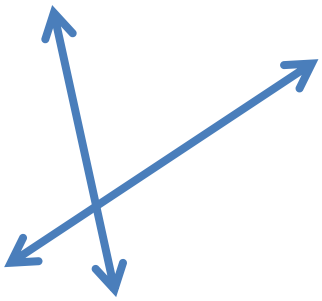 intersecting	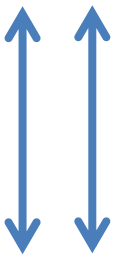 parallel	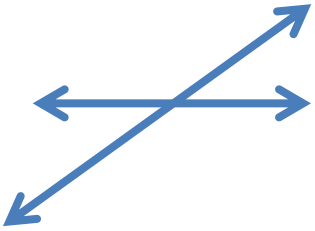 intersecting

Draw the following:

Parallel lines 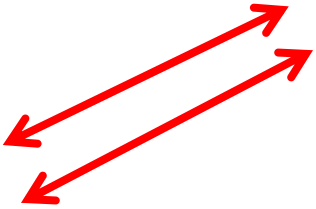	Perpendicular lines 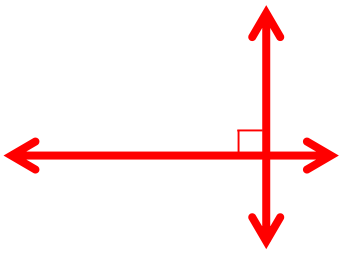	Intersecting lines 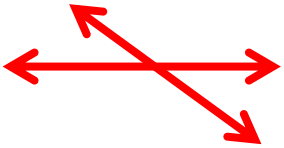